CH. 3

FORCES AND MOMENTS TRANSMITTED BY SLENDER MEMBERS

3.1 Introduction

→ In this and the following two chapters we shall reexamine the significance of the separate steps of (2.1) in order to lay a more secure foundation for our subsequent study of complete problems which again require the simultaneous consideration of all three steps. In this chapter we shall be concerned only with step 1, the study of forces and the equilibrium requirements, as applied to slender members.

cf. Steps of (2.1)

i) Study of forces and equilibrium requirements

ii) Study of deformation and conditions of geometric fit

iii) Application of force-deformation relations

▶ Definition of slender members

→ We shall note that a large portion of the load-carrying members can be classified as slender members. By a slender member we mean any part whose length is much greater (say at least five times greater) than either of its cross-sectional dimensions.

cf. This classification includes such things as beams, columns, shafts, rods, stringers, struts, and links. Even if a long, thin rod is formed into a hoop or a coil spring whose diameter is large compared with the thickness of the rod, it still retains its identity as a slender member

3.2 General Method

▶ <u>Definition of the direction of force vector in 3-D</u>

$$F_{xy}$$

i) The former, x, is the direction of the area vector which is perpendicular to the area.

ii) The latter, y, is the direction of the force or moment vector.

iii) F_{xy} means that y direction force is applied on y-z plane.

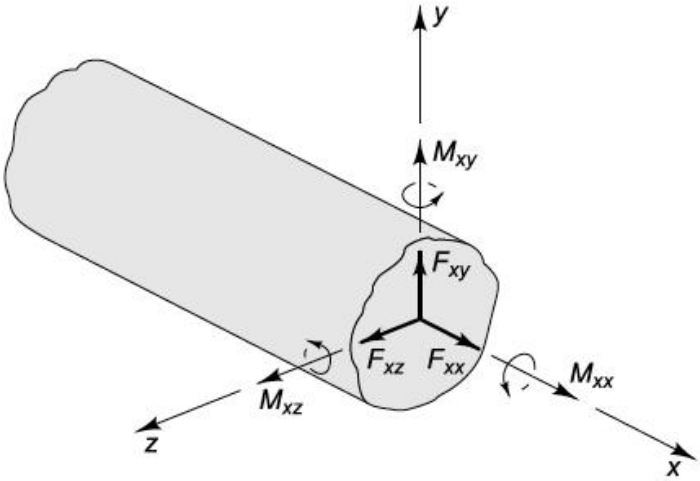

Fig. 3.1 *Forces and moments acting on a section of a member*

F_{xx} *Axial force.* This component tends to elongate the member and is often given the symbol F or F_x. We discussed such forces in Chaps. 1 and 2.

F_{xy}, F_{xz} *Shear force.* These components tend to shear one part of the member relative to the adjacent part and are often given the symbols V, or V_y and V_z.

M_{xx} *Twisting moment.* This component is responsible for the twisting of the member about its axis and is often given the symbol M_t or M_{tx}.

M_{xy}, M_{xz} *Bending moments.* These components cause the member to bend and are often given the symbols M_b, or M_{by} and M_{bz}.

▶ Sign convention for consistency and reproducibility of analyses

i) Positive when the force or moment component acts on a positive face in a positive coordinate direction. The force and moment components shown in Fig. 3.1 all are positive according to this convention.

ii) Positive when the force or moment component acts on a negative face in a negative coordinate direction.

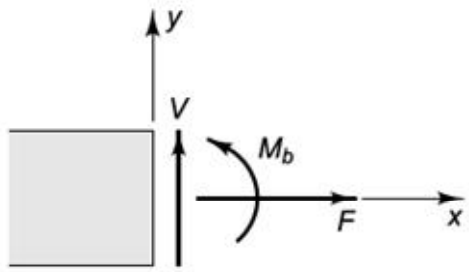

Fig. 3.3 *Force and moment components in two dimensions*

For 2-D case (say, the *xy* plane), the only three components remain: the axial force (F), the shear force (V), and the bending moment (M_b)

▶ The steps involved in solving for the forces and moments in a slender member

i) **Idealization**: Idealize the actual problem, i.e., create a model of the system, and isolate the main structure, showing all forces acting on the structure.

ii) **Determining external forces or moments**: Using the equations of equilibrium ($\sum \mathbf{F} = 0$ and $\sum \mathbf{M} = 0$), calculate any unknown external or support forces.

iii) **Determining internal forces or moments**: Cut the member at a section of interest, isolate one of the segments, and repeat step 2 on

that segment.

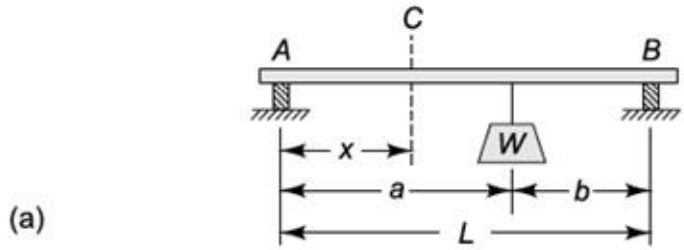

Fig. 3.4 *Example 3.1. Calculation of shear force and bending moment at a section of a beam*

▶ <u>Example 3.1</u> As an example, let us consider a beam supporting a weight near the center and resting on two other beams, as shown in Fig. 3.4 (a). It is desired to find the forces and moments acting at section C.

▷ Assumption

i) If the beam is not completely rigid, it will tend to bend slightly, as in Fig. 3.4 (b). When the coefficient of friction is small, we can be satisfied that the friction forces will be small compared with the normal forces. On the basis of these considerations we idealize the system in Fig 3.4 (c), where we have shown vertical reactions at A and B.

ii)

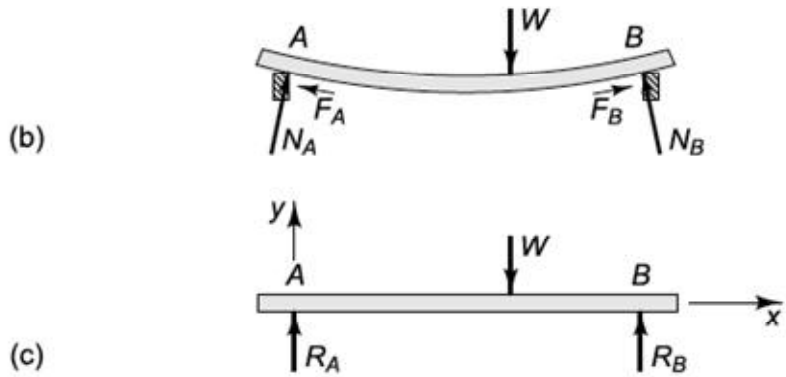

Fig. 3.4 *Example 3.1. Calculation of shear force and bending moment at a section of a beam*

In Fig. 3 4 (c) we have also neglected the weight of the beam

▷Equilibrium

$\sum F_y = 0; \qquad R_A + R_B = W$ (a)

$\sum M_A = 0; \qquad R_B L = Wa$ (b)

→ Although it is not difficult to solve (a) and (b) simultaneously for R_A and R_B, we may note that it is often possible to avoid simultaneous equations by using alternative forms of the equilibrium requirements

$\sum M_B = Wb - R_A L = 0$ (c)

$\therefore \ \mathrm{R_A} = \frac{Wb}{L}, \qquad R_B = \frac{Wa}{L}$

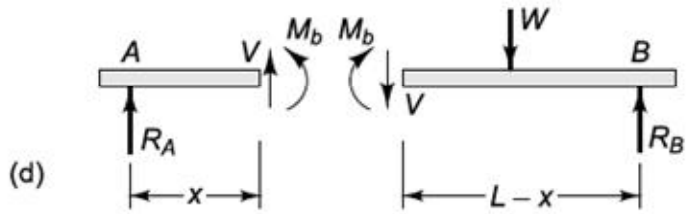

Fig. 3.4 *Example 3.1. Calculation of shear force and bending moment at a section of a beam*

▷F.B.D.

▷Equilibrium

$\sum F_y = 0; \qquad V + R_A = 0;$

$\therefore \ \mathrm{V} = -\mathrm{R_A} = -\frac{Wb}{L}$

$\sum M_A = 0; \qquad M_b + Vx = 0$

$\therefore \ M_b = R_A x = \frac{Wb}{L} x$

▶ Diagrams for shear force and bending moment

i) Shear-force diagram (S.F.D)

→ A graph which shows shear force plotted against distance along a beam

ii) Bending-moment diagram (B.M.D)

→ A similar graph showing bending moment as a function of distance

cf. Axial-force diagrams and twisting-moment diagrams are also employed in discussing slender members

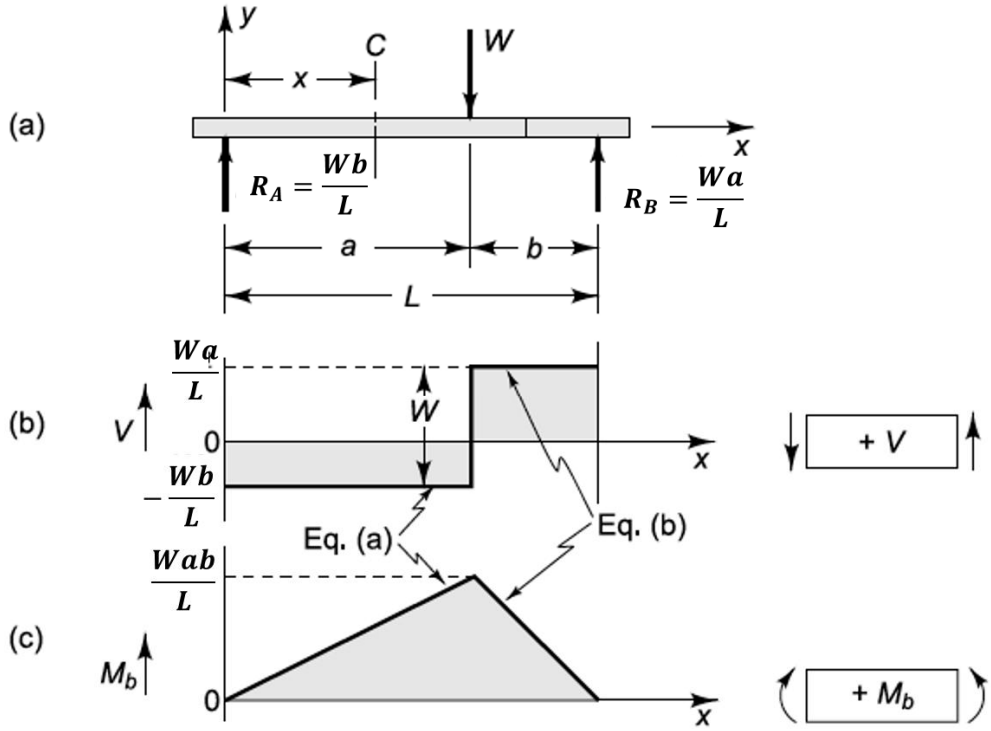

Fig. 3.5 *Example 3.2. Shear-force and bending-moment diagrams for beam of Fig. 3.4(c)*

▶ Example 3.2. It is desired to obtain the shear-force and bending-moment diagrams for the idealized beam of Fig 3.4 (c) which is redrawn in Fig 3.5 (a).

1) <u>For $0 < x < a$</u>

F.B.D are in Fig. 3.4 (d) and in Example 3.1 we obtained the values

$$V = -\frac{Wb}{L}$$
$$M_b = \frac{Wb}{L}x \qquad \text{(a)}$$

We can thus consider Eqs. (a) to define the shear-force and bending-moment diagrams in the range $0 < x < a$.

2) <u>For $a < x < L$</u>

▷F.B.D.

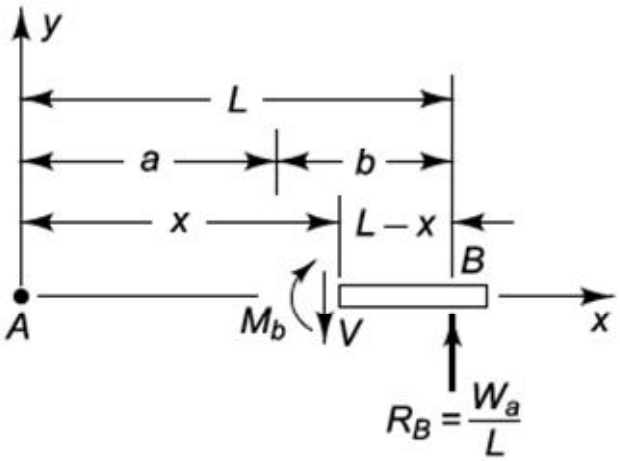

Fig. 3.6 *Example 3.2. Free-body diagram for computing V and M_b when $a < x < L$*

In Fig. 3.6~

▷Equilibrium

$-V + R_B = 0;$

$$\therefore \; V = R_B = \frac{Wa}{L}$$

$-M_B + V(L - x) = 0;$

$$\therefore \; M_B = R_B(L - x) = \frac{Wa}{L}(L - x)$$

3.3 Distributed Load

In the previous section it was assumed that the load acting on the slender member and the support forces were concentrated or "point" forces. Another idealization which is commonly employed is the concept of a continuously distributed loading.

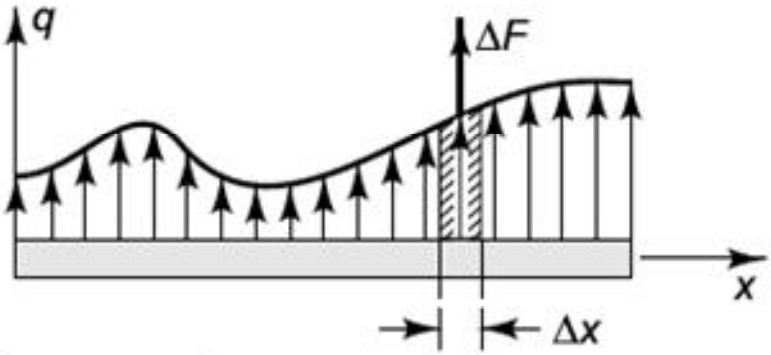

Fig. 3.7 *Distributed load of intensity q*

▶ <u>Intensity of Loading "q"</u>

$$q = lim_{\Delta x \to 0} \Delta F / \Delta x \qquad (3.1)$$

→ Such forces might arise from fluid or gas pressures, or from magnetic or gravitational attractions.

cf. The most common distributions in engineering work

i) Uniform Distribution → $q(x) = constant$

ii) Linearly Varying Distribution → $q(x) = Ax + B$

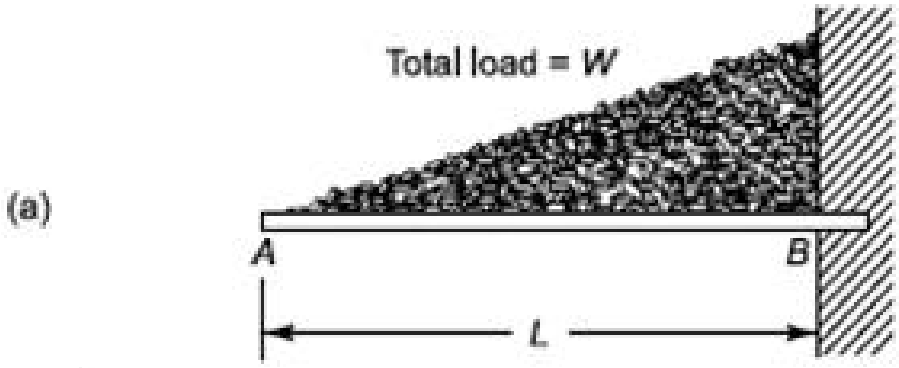

Fig. 3.9 *Example 3.3. Distributed load handled by integration*

▶ <u>Example 3.3</u> Consider the cantilever beam AB, built in at the right end, shown in Fig. 3.9 (a). Bricks having a total weight W have been piled up in triangular fashion. It is desired to obtain shear-force and bending-moment diagrams.

▷ Assumption

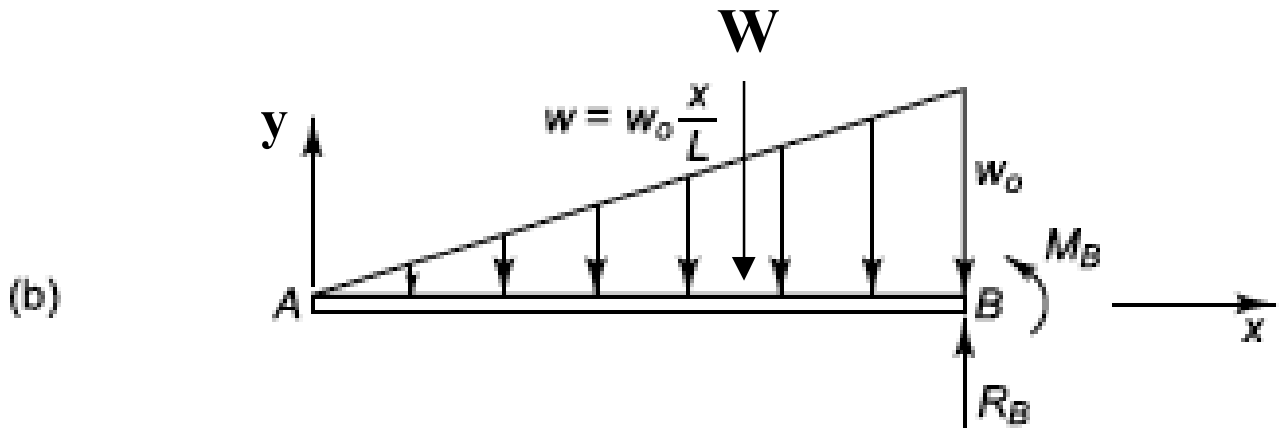

Fig. 3.9 *Example 3.3. Distributed load handled by integration*

→ In Fig. 3.9 (b) the loading has been idealized as a continuous linearly varying distribution of intensity $q = -w = -w_0 x/L$.

▷ Equilibrium (see Fig. 3.9 (c))

1) $\sum F_y = 0$

$-W + R_B = 0$

$R_B = W = \int_0^L w dx$ (a)

→ $R_B = \int_0^L w_0 x/L \, dx = w_0 L/2$ (b)

$(cf.\ w_0 = 2W/L)$ (c)

2) $\sum M_B = 0$

for Δx → 0;

$\int_0^L w(L-x)dx + M_B = 0$ (d)

→ $-\mathrm{M_B} = \int_0^L \frac{w_0 x}{L}(L-x)dx$

$= \frac{w_0}{L}\left(\frac{L^3}{2} - \frac{L^3}{3}\right) = \frac{WL}{3}$ (e)

(c)

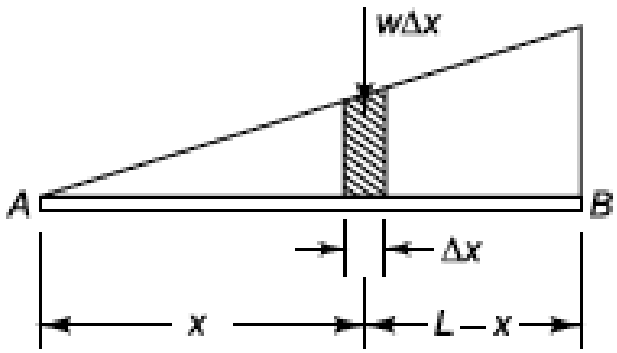

Fig. 3.9 *Example 3.3. Distributed load handled by integration*

▷ Equilibrium (see Fig. 3.9 (d))

→ In here, the variable ξ is introduced as a dummy variable in the integration to avoid confusion with x.

(d)

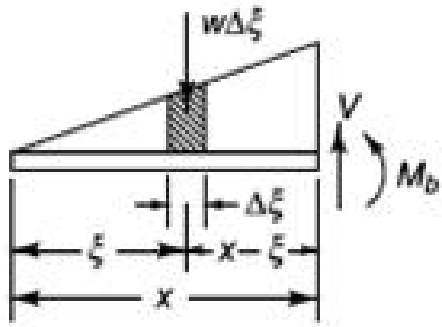

Fig. 3.9 *Example 3.3. Distributed load handled by integration*

1)

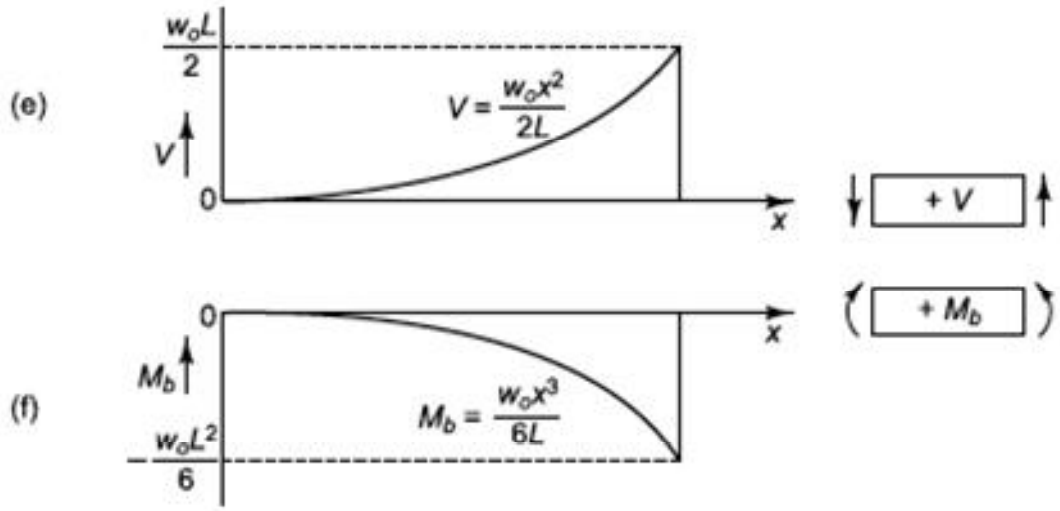

Fig. 3.9 *Example 3.3. Distributed load handled by integration*

$\sum F_y = 0$

$$V = \int_0^x w d\xi = w_0 \frac{x^2}{2L} \qquad \text{(f)}$$

2) $\sum M_B = 0$

$$M_b = -\int_0^x w(x-\xi) d\xi = 0$$

$$= -w_0 \frac{x^3}{6L} \qquad \text{(g)}$$

3.4 Resultant of Distributed Load

→ Two systems of forces are said to be statically equivalent if it takes the same set of additional forces to reduce each system to equilibrium.

▶ <u>Resultant</u>

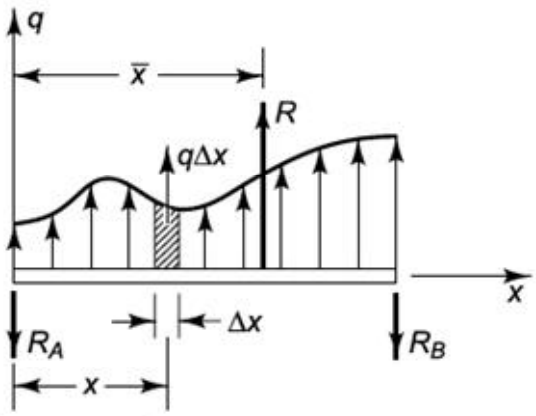

Fig. 3.11 *The resultant R of distributed loading q(x)*

A single force which is statically equivalent to a distribution of forces is called the resultant of the distributed force system.

→ This is permissible only when we are evaluating external reactions on the member; it is not allowable when calculating internal forces and moments.

▷The magnitude of its resultant R and its location $\bar{x}$

1) $\sum F_y = 0$; $\int_0^L q dx - R_A - R_B = 0$

→ $R - R_A - R_B = 0$

2) $\sum M_A = 0$; $\int_0^L x(q dx) - R_B L = 0$

→ $R\bar{x} - R_B L = 0$

$$\therefore\ R = \int_0^L q dx\ ,\ \bar{x} = \int_0^L x q dx / R \qquad (3.2)$$

cf. The centroid of an area in the x-y plane has the coordinates

$$\bar{x} = \int x dA / \int dA\ ,\ \bar{y} = \int y dA / \int dA \qquad (3.3)$$

cf. The centroid of a volume has the coordinates

$$\bar{x} = \int x dV / \int dV\ ,\ \bar{y} = \int y dV / \int dV\ ,\ \bar{z} = \int z dV / \int dV \qquad (3.4)$$

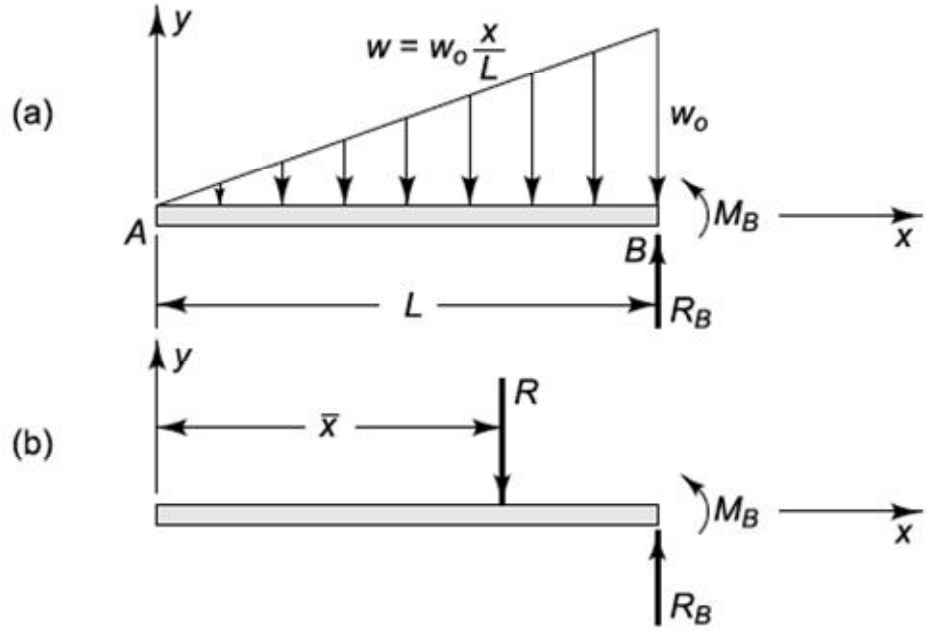

Fig. 3.12 *Example 3.4. A distributed loading is replaced by its resultant*

▶ <u>Example 3.4</u> Figure 3. 12 (a), which is the same as Fig. 3.9 (b), shows the free-body diagram of the cantilever beam AB with a linearly varying distributed load. In Fig. 3. 12 (b) the distributed load has been replaced by a single resultant R at the location $\bar{x}$. Since the loading diagram is a triangle, its area is half the product of base times altitude, and its centroid is two-thirds the distance from vertex to midpoint of opposite side.

$$R = w_0 L/2$$
$$\bar{x} = 2L/3 \qquad \text{(a)}$$

$$\sum F_y = R_B - R = 0;$$

$$\mathrm{R_B} = w_0 L/2 \qquad \text{(b)}$$

$$\sum M_B = R(L - \bar{x}) + M_B = 0;$$

$$\mathrm{M_B} = -w_0 L^2/6 \qquad \text{(c)}$$

It is not permissible to use the above resultant R to calculate shear force and bending moments "within" the beams.

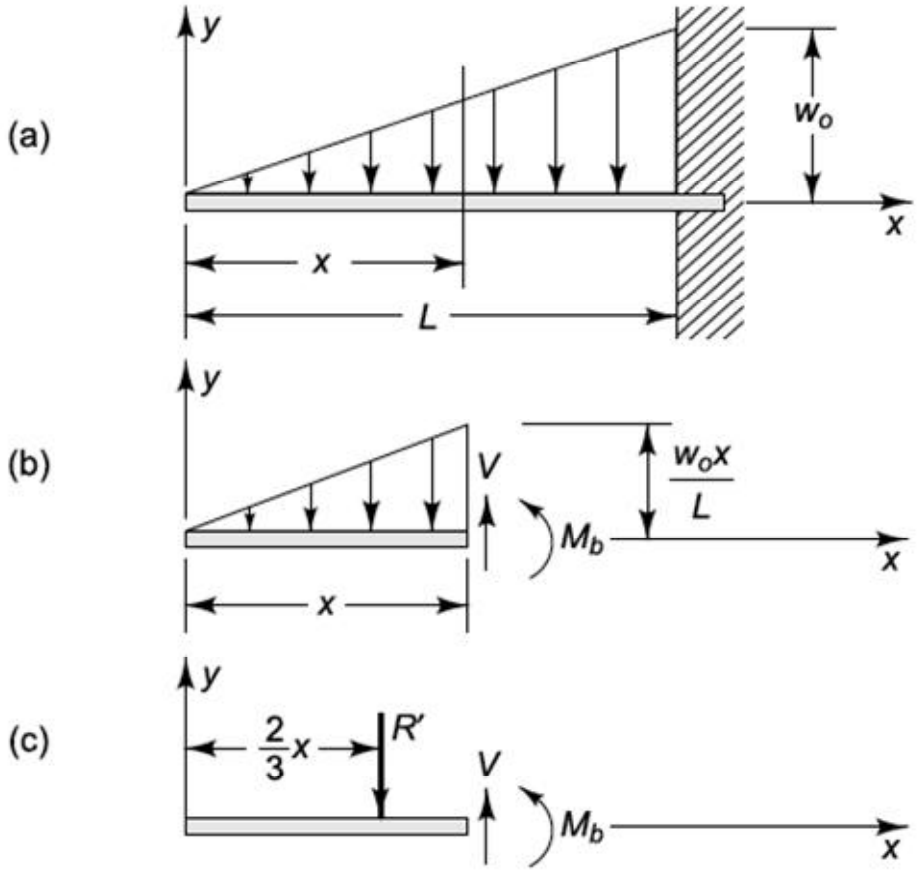

Fig. 3.13 *Example 3.4. Distributed loading on a segment of a beam is replaced by its resultant*

We can, however, "section" the beam at an arbitrary point x, as in Fig. 3.13 (a), and then the shear force and bending moment at the section become external forces for the isolated beam element of Fig. 3.13 (b). We may replace the distributed force acting on the portion of the beam, shown in Fig. 3.13 (b), by its resultant R'.

$$\mathrm{V} = \mathrm{R}' = (w_0 x/L) \cdot x/2 = w_0 x^2/(2L)$$
$$-\mathrm{M_b} = -R'x/3 = -w_0 x^3/(6L) \qquad \text{(d)}$$

3.5 Differential Equilibrium Relationship

→ The conditions of equilibrium combined with a limiting process will lead us to differential equations connecting the load, the shear force, and the bending moment.

→ Integration of these relationships for particular cases furnishes us with an alternative method for evaluating shear forces and bending moments.

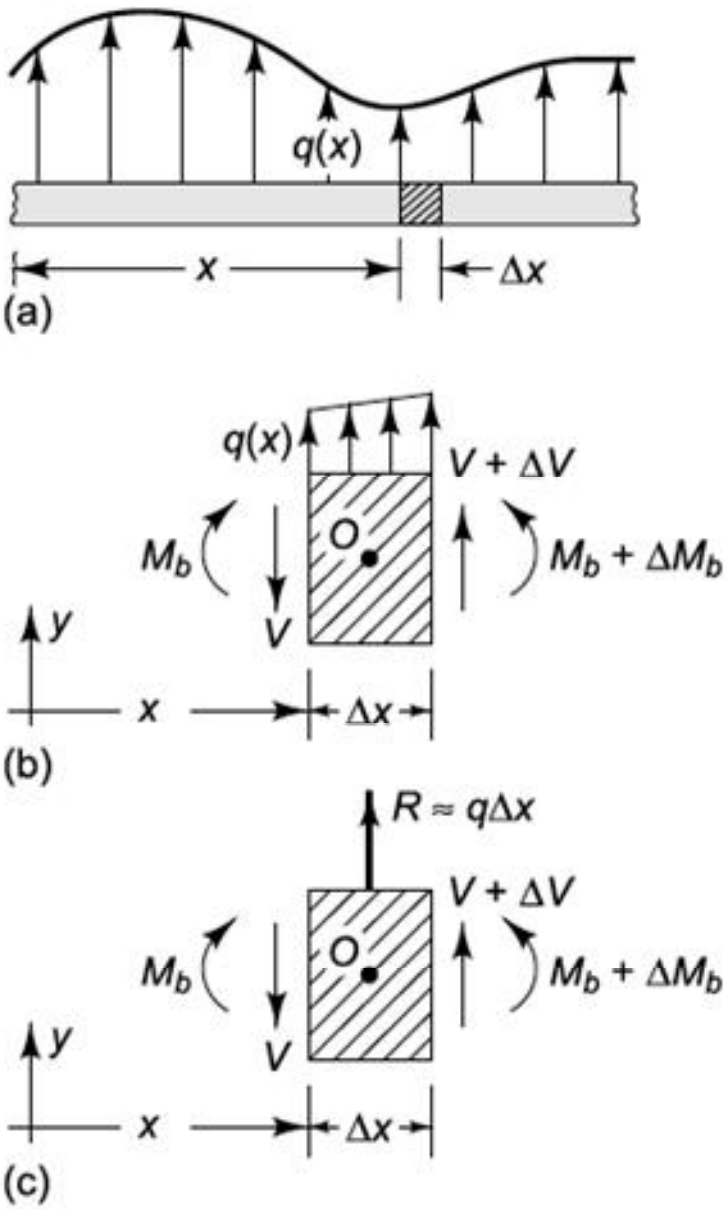

Fig. 3.14 *Free-body diagram of small element isolated from a beam under distributed loading*

▶ Assumption

→ Δx is already so small that we can safely take R to have the magnitude $q\Delta x$ and to pass through O.

▶ Equilibrium (see Fig. 3.14 (c))

$\sum F_y = (V + \Delta V) + q\Delta x - V = 0$

$\sum M_O = (M_b + \Delta M_b) + (V + \Delta V)\Delta x/2 + V\Delta x/2 - M_b = 0$

→ $\Delta M_b + V\Delta x + \Delta V\Delta x/2 = 0$ (3.9)

$\therefore\ \Delta V/\Delta x + q(x) = 0,\ \Delta M_b/\Delta x + V = -\Delta V/2$ (3.10)

For $\Delta x \to 0$;

$$\boxed{\begin{aligned} & dV/dx + q = 0 && (3.11) \\ & dM_b/dx + V = 0 && (3.12) \\ \therefore\ & d^2M_b/dx^2 - q = 0 \end{aligned}}$$

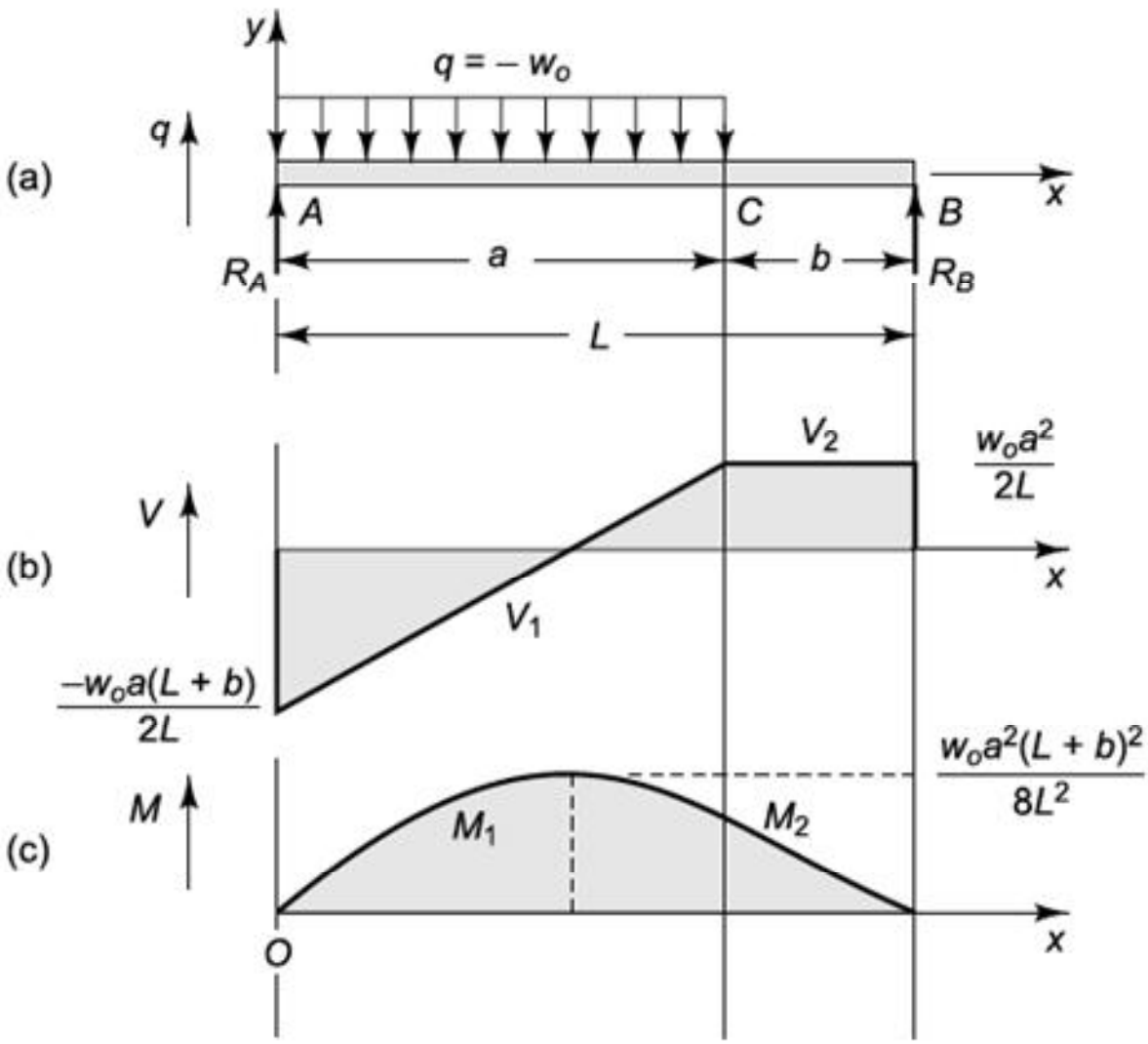

Fig. 3.16 *Example 3.6*

▶ Example 3.6 Consider the beam shown in Fig. 3.16 (a) with simple transverse supports at A and B and loaded with a uniformly distributed load $q = -w_0$ over a portion of the length. It is desired to obtain the shear-force and bending-moment diagrams. In contrast with the previous example, it is not possible to write a single differential equation for V and M which will be valid over the complete length of the beam.

cf. At least without inventing a special notation, as will be done in the next section.

cf. Instead let subscripts 1 and 2 indicate values of variables in the loaded and unloaded segments of the beam.

▷For $0 < x < a$

$dV_1/dx - w_0 = 0$

→ $V_1 - w_0 x = C_1$ (∵ Indefinite integration)

$dM_{b1}/dx + w_0 x + C_1 = 0$

→ $M_{b1} + (1/2)w_0 x^2 + C_1 x = C_3$ (∵ Indefinite integration)

▷For $a < x < L$

$dV_2/dx = 0$

→ $V_2 = C_2$ (∵ Indefinite integration)

$dM_{b2}/dx + C_2 = 0$

→ $M_{b2} + C_2 x = C_4$ (∵ Indefinite integration)

▷B.C.

i) $M_{b1}(0) = 0$

ii) $M_{b2}(L) = 0$

iii) $at\ x = a,\ V_1 = V_2$

iv) $at\ x = a,\ M_{b1} = M_{b2}$

$\therefore\ C_1 = -(1/2)w_0 a(L+b)/L \quad C_2 = (1/2)(w_0 a^2)/L$

$C_3 = 0, \qquad C_4 = (1/2)w_0 a^2$

$\therefore\ V_1(x) = w_0 x - (1/2)w_0 a(L+b)/L \quad (0 \le x \le a)$

$V_2(x) = (1/2)w_0 a^2/L \quad (a \le x \le L)$

$M_{b1}(x) = (1/2)w_0 a(L+b)x/L - (1/2)w_0 x^2 \quad (0 \le x \le a)$

$M_{b2}(x) = (1/2)w_0 a^2 - (1/2)w_0 a^2 x/L \quad (a \le x \le L)$

→ Clearly if the loading requires separate representations for a number of segments each with its own differential equation form, it becomes very awkward to carry along the additional arbitrary constants which are later eliminated by matching the *V*'s and *M*'s at the junctions of the segments.

3.6 Singularity Function

→ The unique characteristics of a special mathematical apparatus is to write a single differential equation with discontinuous functions.

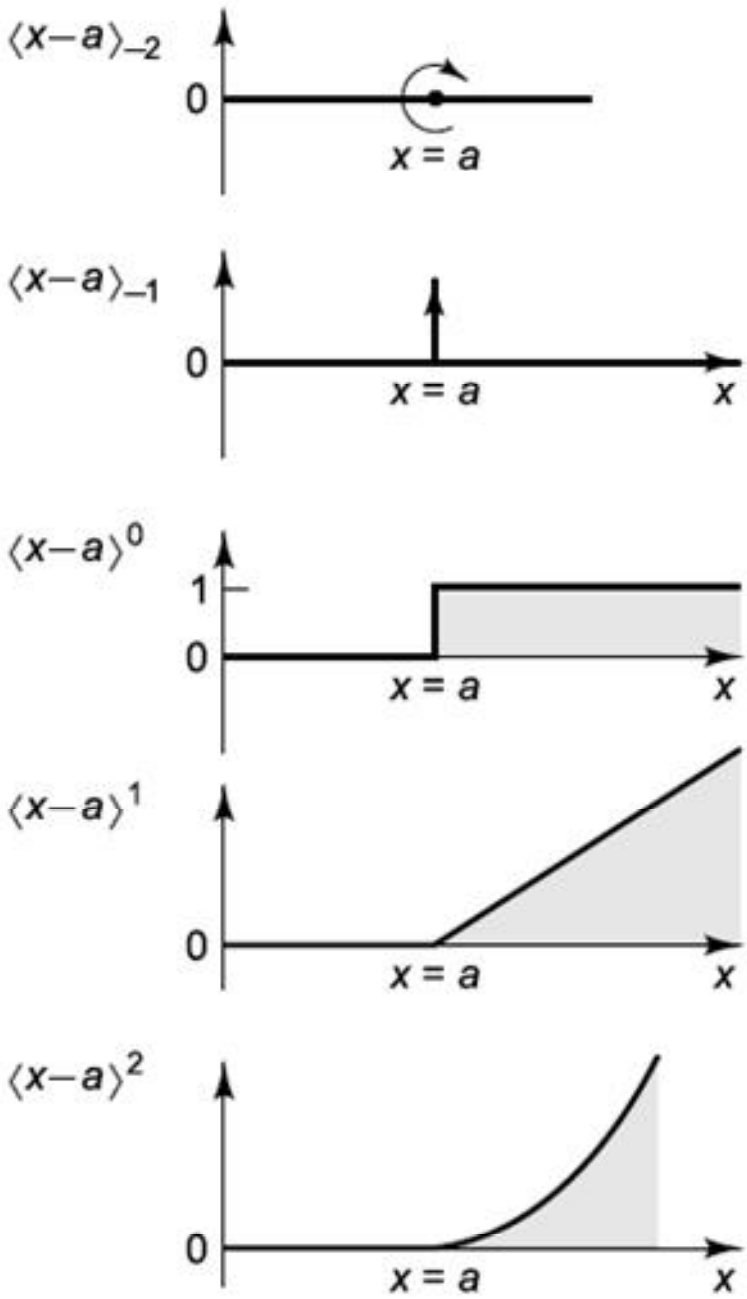

Fig. 3.17 *Family of singularity functions*

▶ $F_n(x) =< x - a >^n = \begin{cases} 0 & x < a \\ (x-a)^n & x \geq a \end{cases}$

(where $n = 0, 1, 2, 3, \cdots$)

$$\int_{-\infty}^{x} < x - a >^n \; dx =< x - a >^{n+1}/(n+1) \tag{3.16}$$

▶ $F_n(x) =< x - a >_n = \begin{cases} 0 & x \neq a \\ \infty & x = a \end{cases}$

(where $n = -1, -2, \cdots$)

cf. $F_n(x) =< x - a >^n = (x-a)^n < x - a >^0$

$$\int_{-\infty}^{x} < x - a >_{-2} \, dx =< x - a >_{-1}$$

$$\int_{-\infty}^{x} < x - a >_{-1} \, dx =< x - a >^0 \tag{3.17}$$

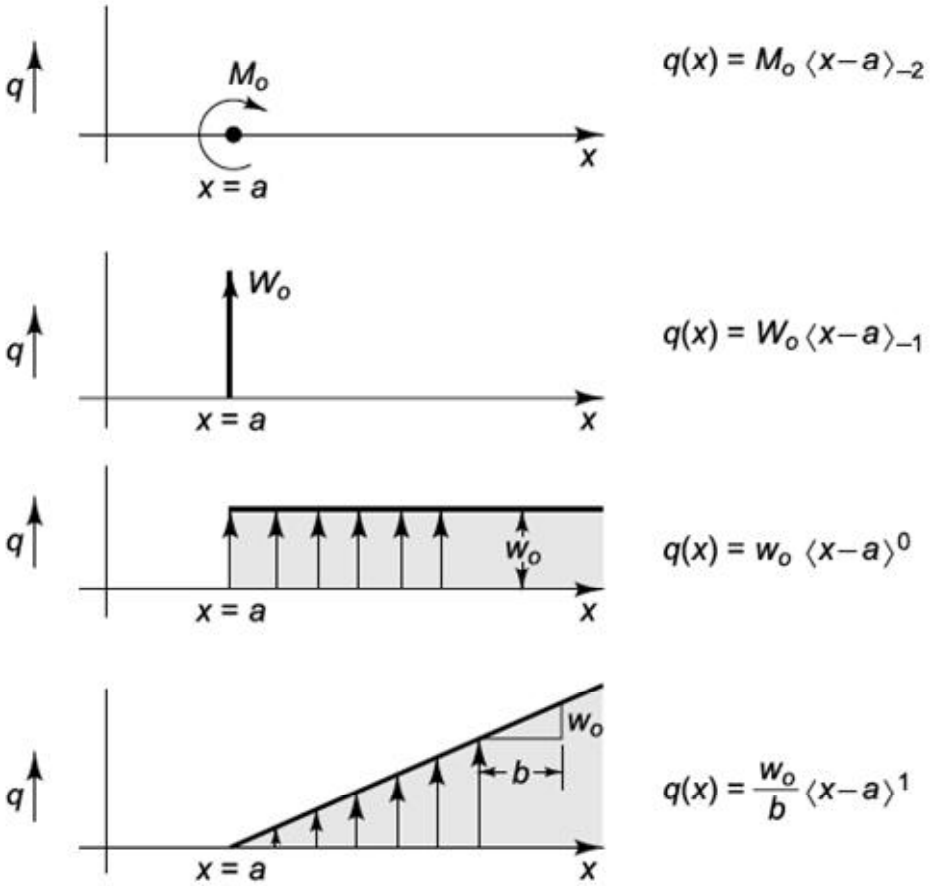

Fig. 3.18 *Examples of loading intensities represented by singularity functions*

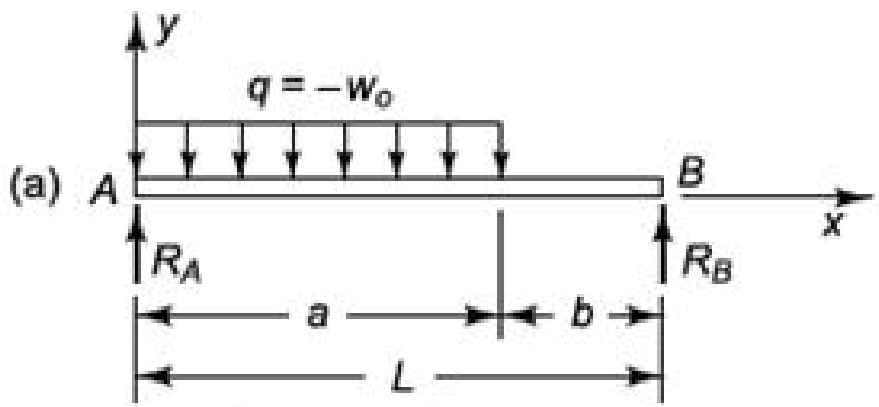

Fig. 3.19 *Example 3.7*

▶ <u>Example 3.7</u> We consider the problem studied in Example 3.6 again, but we shall utilize the singularity functions.

→ Fully aware of the cases ① and ②. Case ② is more powerful than case ①.

① Solve by calculating the support reactions separately (When the problem requires the maximum shear force and moment)

$q(x) = -w_0 + w_0 < x - a >^0$ (a)

$V(x) = w_0 x - w_0 < x - a >^1 + C_1$ (b)

B.C.) $V(0) = C_1 = -R_A$

From $\sum M_B = 0$;

$-R_A = -\frac{w_0 a}{L}(b + a/2)$ (c)

$\therefore\ M_b(x) = -w_0 x^2/2 + \frac{w_0}{2} < x - a >^2 + \frac{w_0 a}{L}(b + a/2) + C_2$ (d)

B.C.) $M_b(0) = 0$;

$\therefore\ C_2 = 0$

② Solve by putting the support reactions into the unknown constants (When the problem requires the support reactions)

$q(x) = R_A\langle x\rangle_{-1} - w_0\langle x\rangle^0 + w_0\langle x - a\rangle^0 + R_B\langle x - L\rangle_{-1}$ (e)

Since $V(-\infty) = 0$,

$-V(x) = \int_{-\infty}^{x} q(x)\, dx$

$= R_A\langle x\rangle^0 - w_0\langle x\rangle^1 + w_0\langle x - a\rangle^1 + R_B\langle x - L\rangle^0$ (f)

Since $M(-\infty) = 0$,

$M_b(x) = -\int_{-\infty}^{x} V(x)\, dx$

$= R_A\langle x\rangle^1 - \frac{w_0}{2}\langle x\rangle^2 + \frac{w_0}{2}\langle x - a\rangle^2 + R_B\langle x - L\rangle^1$ (g)

→ If we make *x* just slightly larger than *x*=*L*, the shear force (*V*) and the bending moment (M_b) should vanish, that is,

$V(L) = R_A - w_0 L + w_0(L - a) + R_B = 0$ → Shear force balance

$M_b(L) = R_A L - \frac{w_0}{2}L^2 + \frac{w_0}{2}(L - a)^2 = 0$ → Bending moment balance

→ $R_A = \frac{w_0}{2}\frac{L^2-b^2}{L}$

cf. The satisfaction of the equilibrium requirements for every differential element of the beam implies satisfaction of the equilibrium requirements of the entire beam.

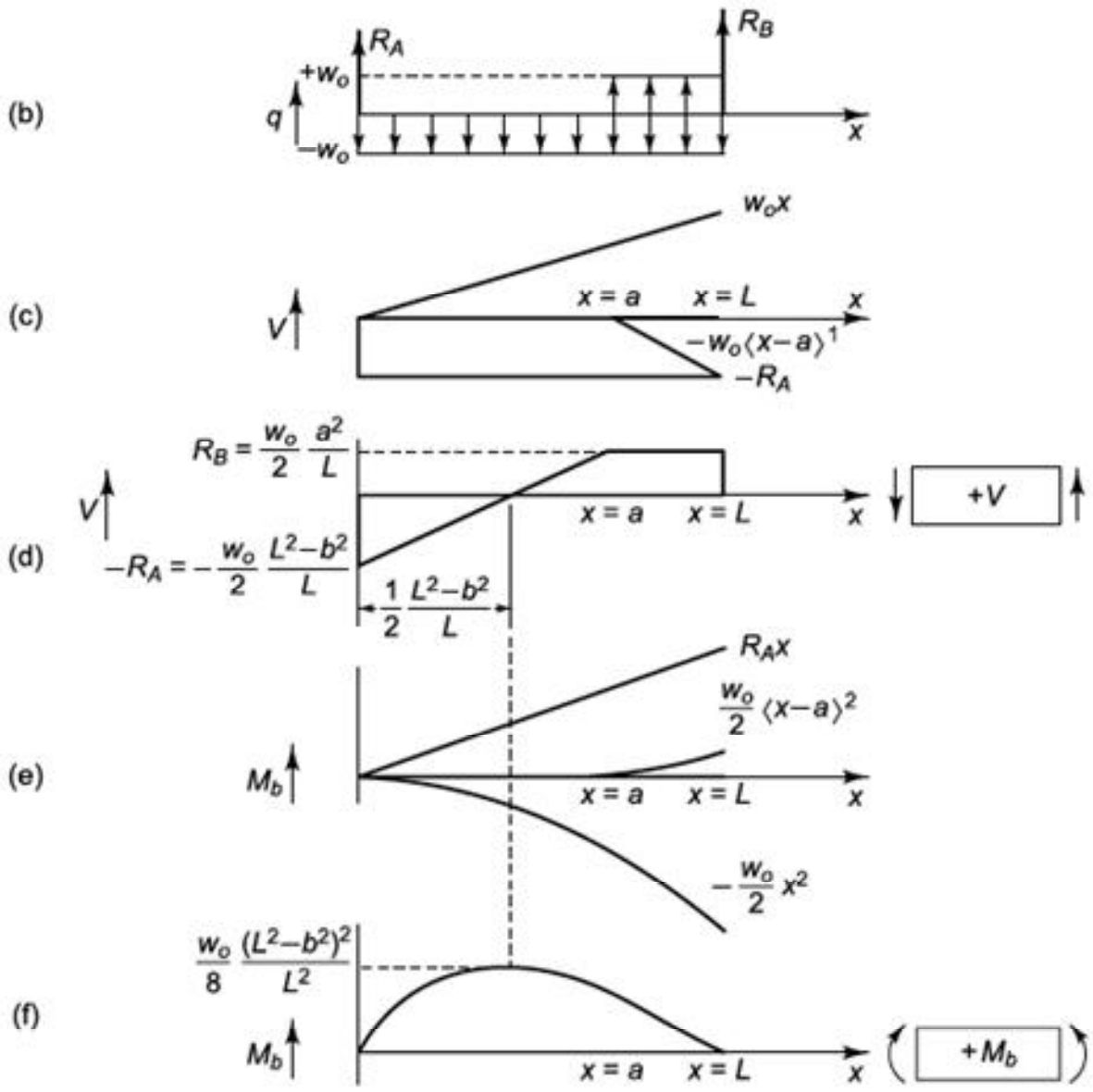

Fig. 3.19 *Example 3.7*

▶ Example 3.8 In Fig. 3.20 (a) the frame BAC is built-in at B and subjected to a load P at C. It is desired to obtain shear-force and bending-moment diagrams for the segment AB.

(a)

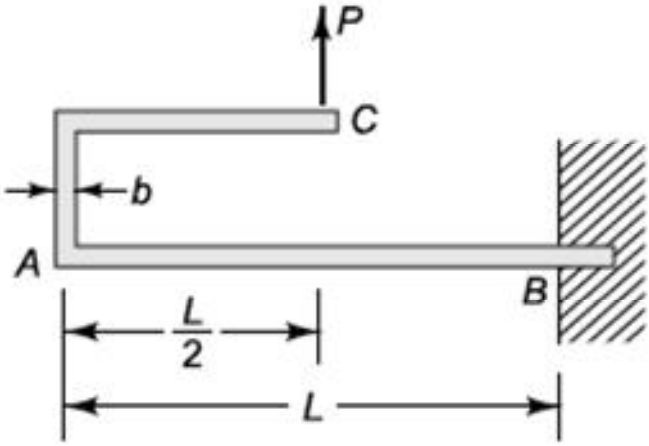

Fig. 3.20 Example 3.8

Sol) Since there is no loading between A and B,

$q(x) = 0$

$\therefore$ from $dV/dx + q = 0$;

$\therefore\ V(x) = C_1$ (a)

where $C_1 = -P$ because of the assumed concentrated force at A.

Integrating again using $dM_b/dx + V = 0$ we find

$M_b(x) = Px + C_2$ (b)

Now, $M_b(0) = -PL/2$

$\therefore\ C_2 = -PL/2$

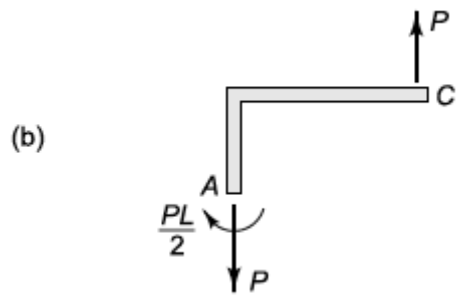

Fig. 3.20 Example 3.8

$\therefore\ V(x) = -P$

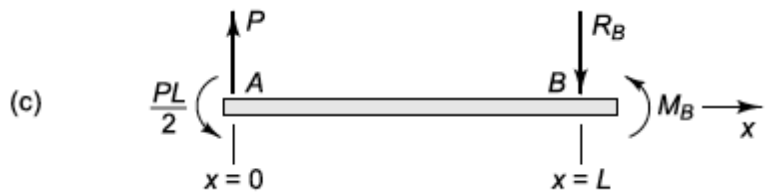

Fig. 3.20 Example 3.8

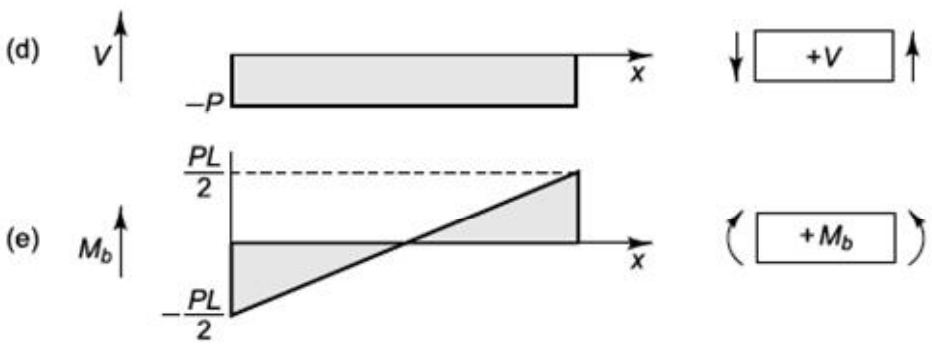

Fig. 3.20 Example 3.8

$M_b(x) = Px - PL/2$

▶ In general, the algebraic work is simplified if all the reactions are determined first from overall equilibrium (assuming that this can be done). However, whatever route is followed, all constants of integration must be evaluated carefully from the support conditions. Let us consider another example in which it is necessary to include the reactive forces into the loading term.

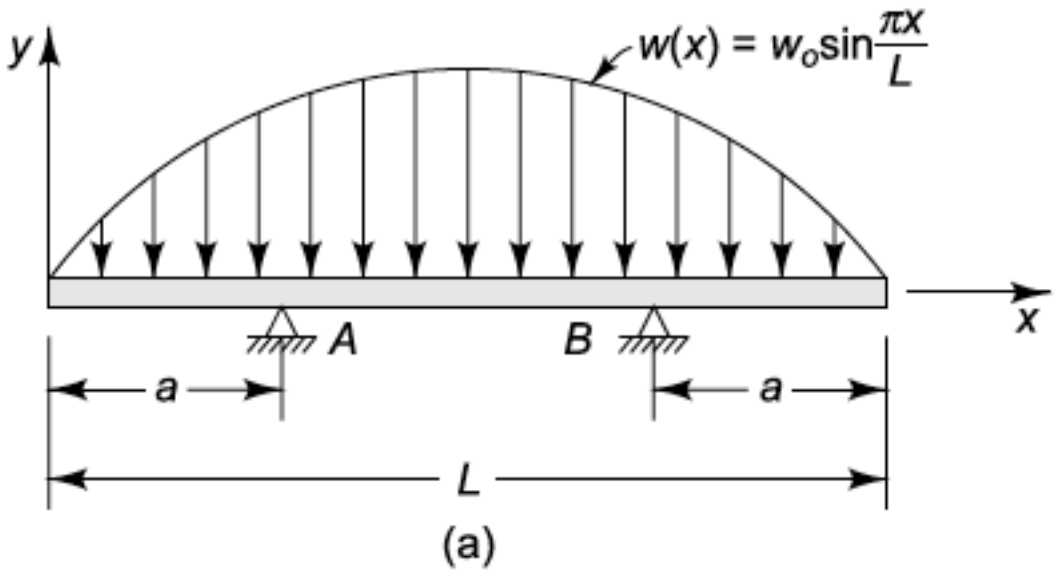

Fig. 3.21 *Example 3.9*

▶ <u>Example 3.9</u> The loading on a beam is assumed to have the shape shown in Fig 3.2l (a). It is required to find the location of the supports A and B such that the bending moment at the midpoint is zero.

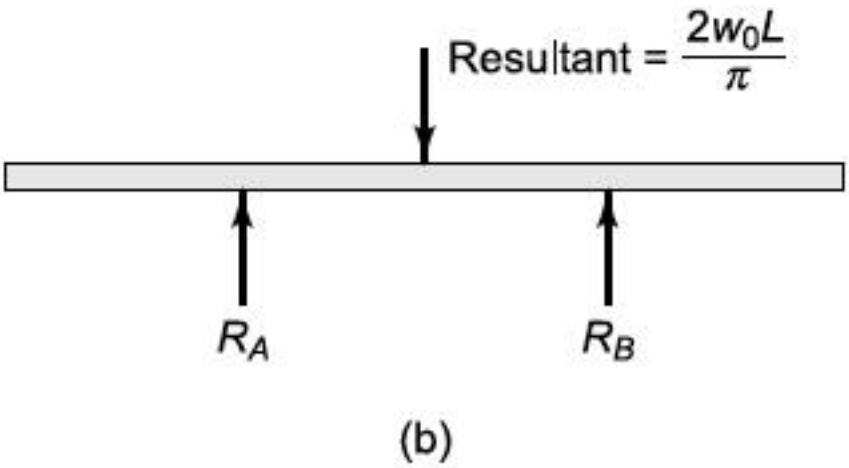

Fig. 3.21 *Example 3.9*

Sol)

$R_A = R_B = R/2$ (a)

Here, $R = \int_0^L w(x)dx = w_0 \int_0^L \sin\frac{\pi x}{L}\, dx = 2w_0L/\pi$ (b)

$\therefore\ q(x) = -w_0 \sin\frac{\pi x}{L} + \frac{w_0L}{\pi}\langle x-a\rangle_{-1} + \frac{w_0L}{\pi}\langle x-(L-a)\rangle_{-1}$ (c)

$\rightarrow\ V(x) = -\frac{w_0L}{\pi}\cos\frac{\pi x}{L} - \frac{w_0L}{\pi}\langle x-a\rangle^0 - \frac{w_0L}{\pi}\langle x-(L-a)\rangle^0 + C_1$ (d)

B.C.) $V(0) = 0 \rightarrow C_1 = w_0L/\pi$ (e)

$$M_b(x) = -\frac{w_0L}{\pi}\left(x - \frac{L}{\pi}\sin\frac{\pi x}{L}\right) + \frac{w_0L}{\pi}\langle x-a\rangle^1$$

$$+\frac{w_0L}{\pi}\langle x-(L-a)\rangle^1 + C_2 \quad \text{(f)}$$

B.C.) $M_b(0) = 0 \rightarrow C_2 = 0$

cf. M_b will vanish at $x = L/2$ if $a = L/\pi$.

3.7 Fluid Force

→ In a liquid at rest the pressure at a point is the same in all directions.

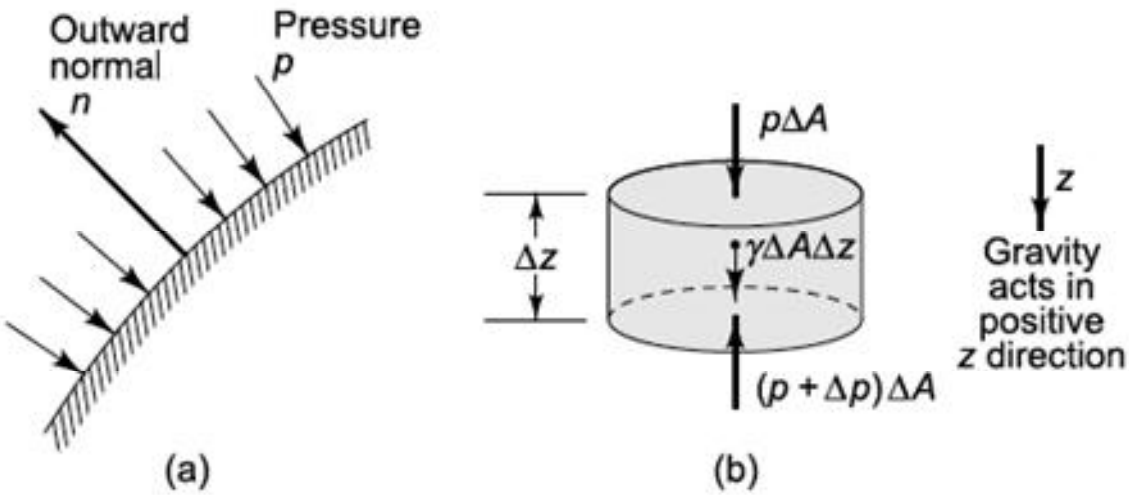

Fig. 3.22 *(a) Fluid pressure acts normal to the surface; (b) element of fluid in a gravity field*

▶ A simple equilibrium consideration for a fluid under the action of gravity as shown in Fig 3.22.

$$p\Delta A + \gamma \Delta A \Delta z - (p + \Delta p)\Delta A = 0 \qquad (\gamma\text{: weight density})$$

In the limit,

$$dp/dz = \gamma$$

B.C.) if $p = p_0$ at $z = 0$

$$p = \gamma z + p_0$$

∴ Fluid pressure acts normal to a surface and is a linear function of depth.

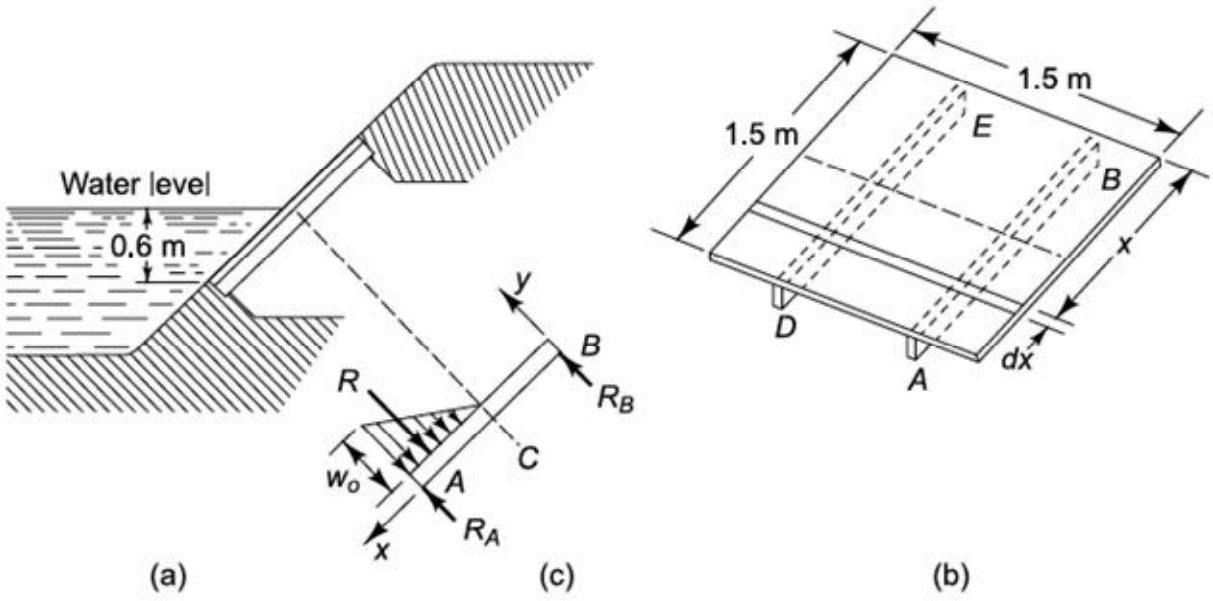

Fig. 3.23 *Example 3.10*

▶ <u>Example 3.10</u> Fig. 3.23 shows a 1.5-m-square gate which is retaining the water at half the length of the gate as shown. If it is assumed that the total pressure load on the gate is transmitted to the supports at A, B, D, and E by means of symmetrically located simply supported beams *AB* and *DE*, find the maximum bending moment in the beams. The bottom edge *DA* of the gate is 0.6 m below the water line, and $\gamma = 9.8\ \mathrm{kN/m^3}$.

$$p_A = \gamma z_A = (9.8)(0.6) = 5.88\ \text{kN/m}^2 \qquad \text{(a)}$$

$$\therefore\ w(x) = (1.5/2) \times p(x) \ \text{ and } \ w_0 = 0.75 p_A \qquad \text{(b)}$$

▷For beam AB

$$\therefore\ q(x) = -(w_0/0.75) < x - 0.75 >^1 \qquad \text{(c)}$$

$$-V(x) = -(2/3) \times w_0 < x - 0.75 >^2 + C_1 \qquad \text{(e)}$$

B.C.) $V(0) = -R_B = -C_1$

Since, $\sum M_A = 0 \ \rightarrow\ 1.5R_B = (1/4)R \ \rightarrow\ R_B = (1/16)w_0$

$$\rightarrow\ M_b(x) = -(2/9)\, w_0 < x - 0.75 >^3 + (1/16)\, w_0 x + C_2 \qquad \text{(h)}$$

B.C.) $M_b(0) = 0 \ \rightarrow\ C_2 = 0$

$(M_b)_{max}$ is located in this case between A and C at the point where $V = 0$.

From Eq. (e)

$$V(x) = 0 = \frac{2}{3}(4.41)\langle x - 0.75\rangle^2 - \frac{1}{16}(4.41)$$

$$\therefore\ x_0 = 1.056\ \mathrm{m}$$

$$\rightarrow\ M_b(x_0) = 319\ \mathrm{N \cdot m}$$